Name:_____ **Date:**_____

Math 8 HW Section 8.2 Nets of 3D Solids

1.

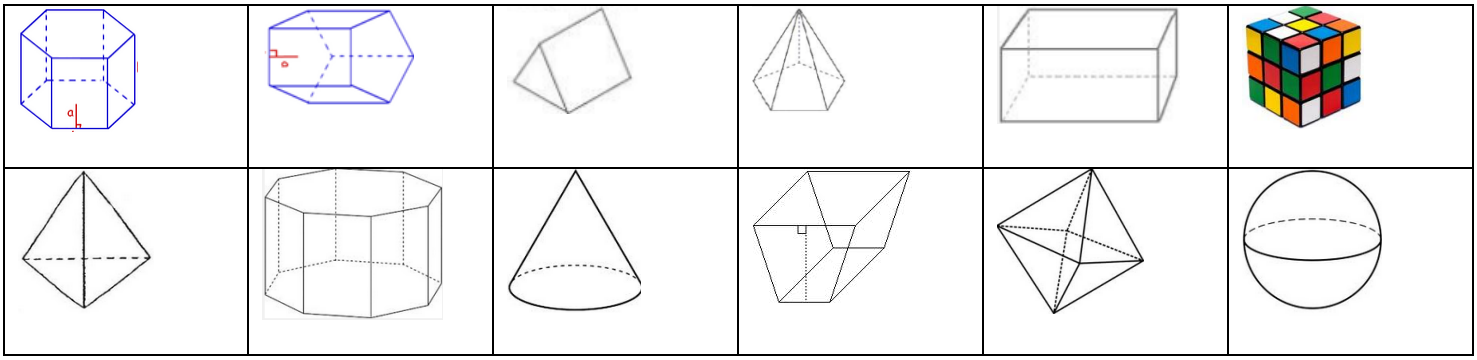

Name each of the following solids:

2.

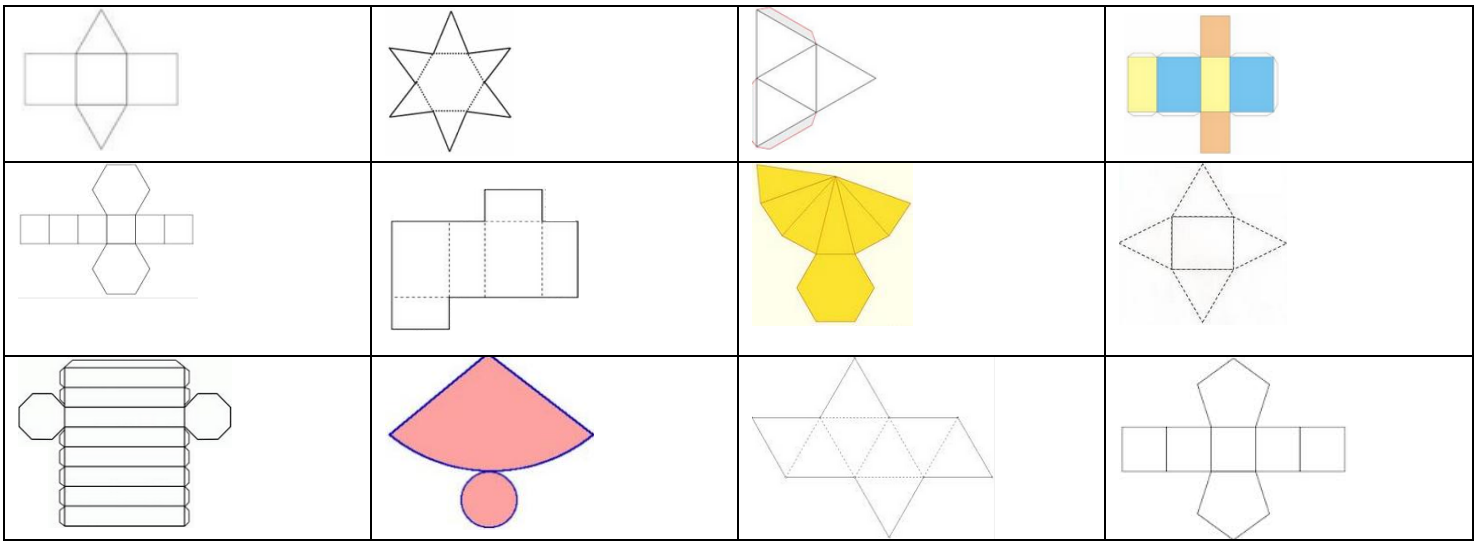

Indicate the solids given each of the following nets:

3. Given each solid on the left, draw a net with the grid provided:

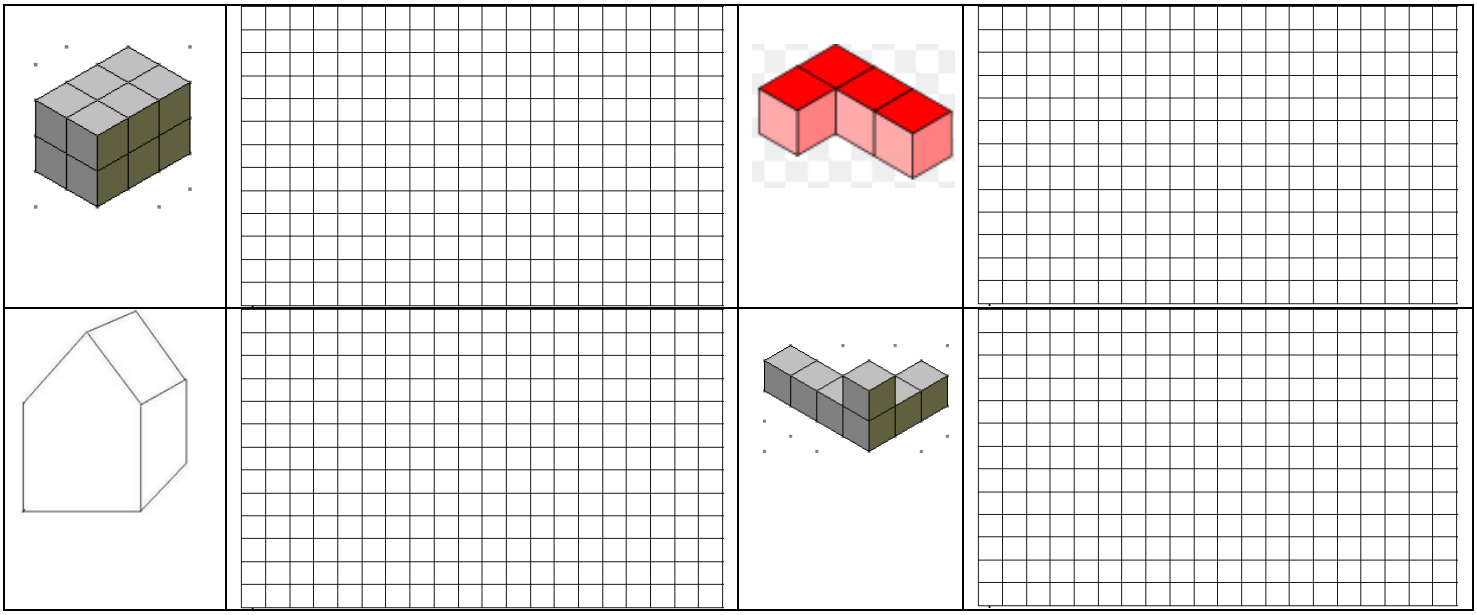

Copyright All Rights Reserved Homework Depot www.BCMath.ca

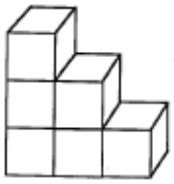

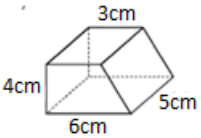

4. What are the differences between Prisms and Pyramids?

5. How many sides does a pentagonal prism have? Draw a pentagonal prism and a net with the space provided

6. Name and draw two solids with 10 sides only.

7.

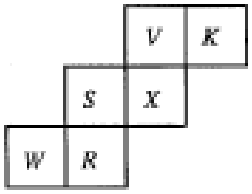

When the figure is cut out and folded to make a cube, the letter W is on one face. Which letter is on the opposite face?

8.

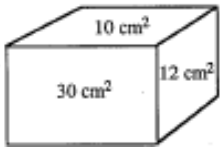

The areas of three of the faces of the rectangular box shown are $10cm^2$, $12cm^2$, and $30cm^2$. What is the volume of the box?

9.

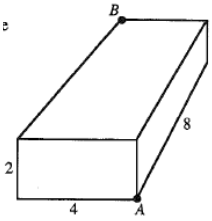

An ant wishes to travel from A to B on the surface of a wooden block with dimensions 2 x 4 x 8 as shown. What is the shortest distance the ant can walk?

Copyright All Rights Reserved Homework Depot www.BCMath.ca